SEQUENCES

A PERIODIC SEQUENCE

A.1 FINDING THE NEXT SHAPE IN THE PATTERN 1-1

MCQ 1:

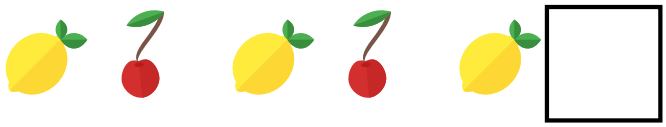

☐ 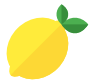

☒ 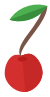

Answer:

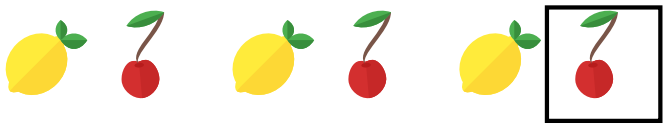

MCQ 2:

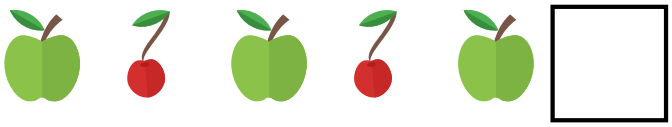

☐ 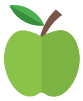

☒ 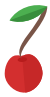

Answer:

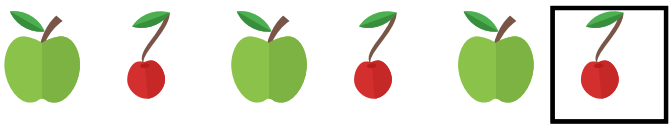

MCQ 3:

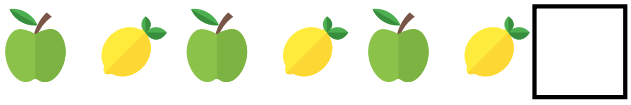

☒ 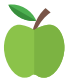

☐ 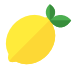

Answer:

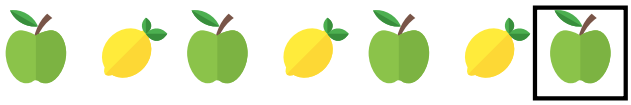

MCQ 4:

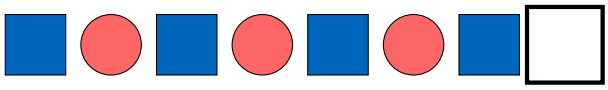

☒ 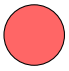

☐ 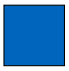

Answer:

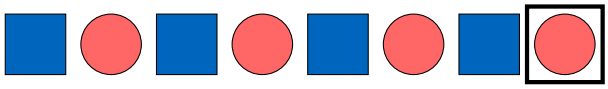

A.2 FINDING THE NEXT SHAPE IN THE PATTERN 1-1-1

MCQ 5:

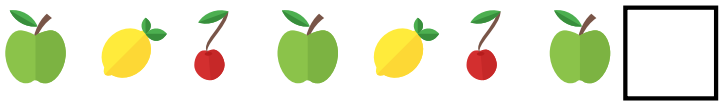

☐ 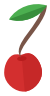

☒ 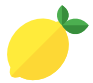

☐ 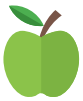

Answer:

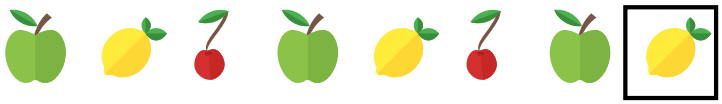

MCQ 6:

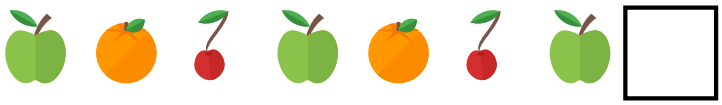

☐ 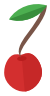

☐ 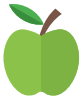

☒ 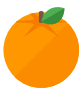

Answer:

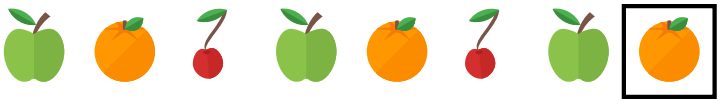

MCQ 7:

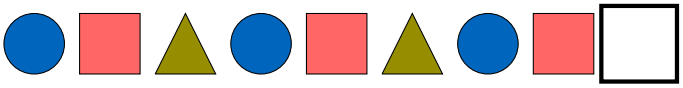

☐ 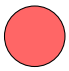

☐ 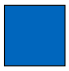

☒ 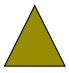

Answer:

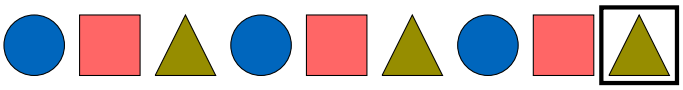

MCQ 8:

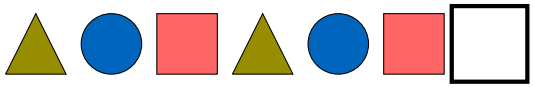

☐ 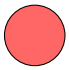

☐ 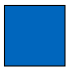

☒ 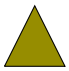

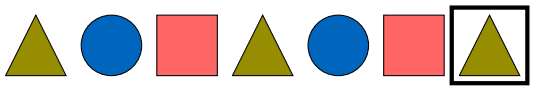

Answer:

A.3 FINDING THE NEXT SHAPE IN THE PATTERN 1-1-1-1

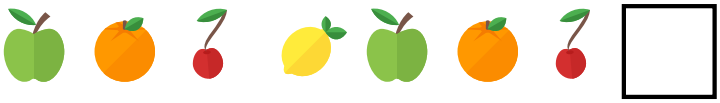

MCQ 9:

☐ 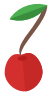

☐ 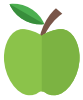

☒ 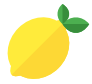

☐ 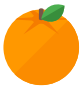

Answer:

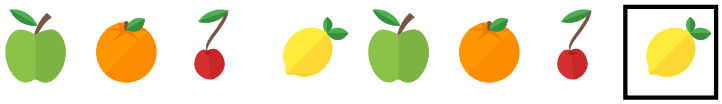

MCQ 10:

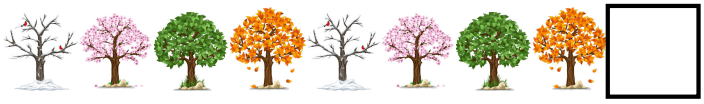

☒ 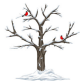

☐ 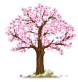

☐ 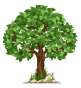

☐ 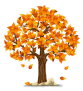

Answer:

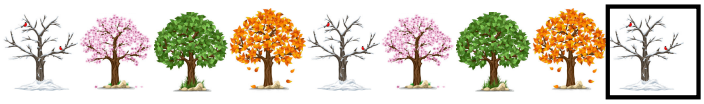

MCQ 11:

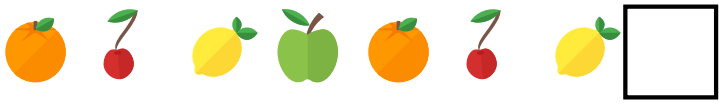

☐ 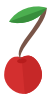

☒ 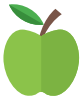

☐ 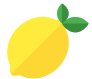

☐ 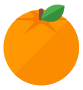

Answer:

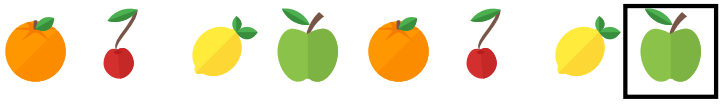

MCQ 12:

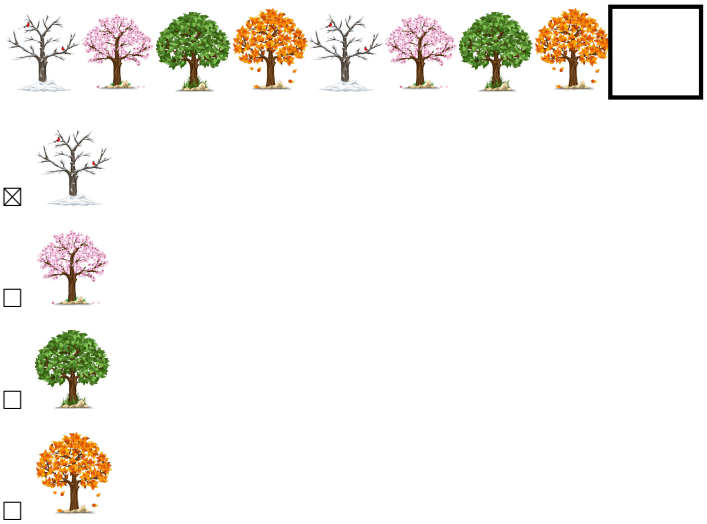

Answer:

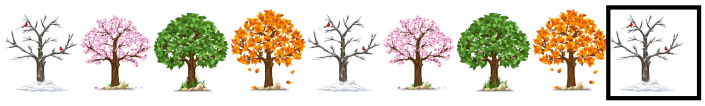

A.4 FINDING THE NEXT SHAPE IN THE PATTERN 2-1

MCQ 13:

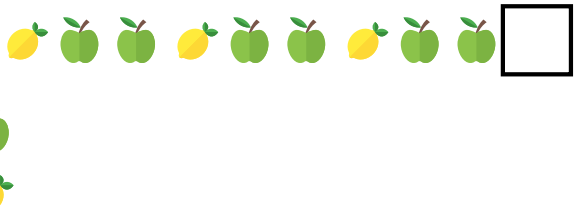

Answer:

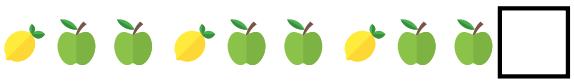

MCQ 14:

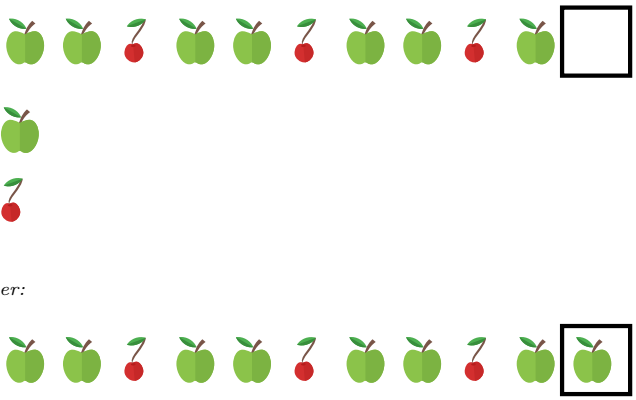

Answer:

MCQ 15:

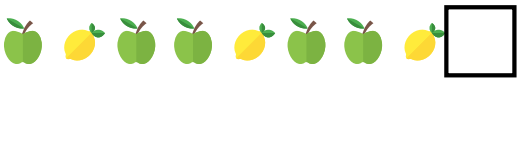

Answer:

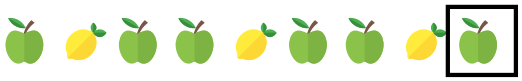

MCQ 16:

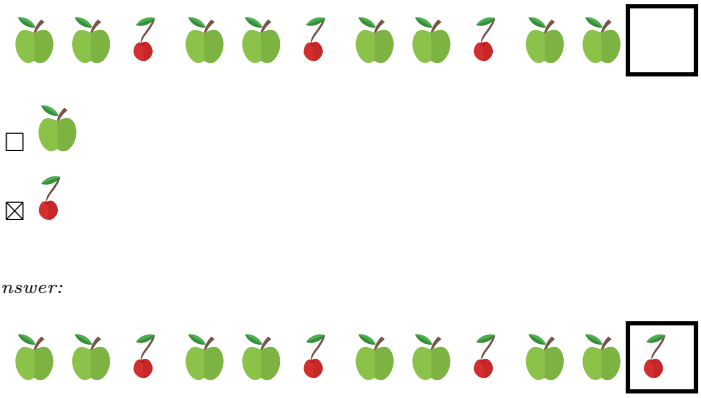

Answer:

B NUMERICAL SEQUENCE

B.1 FINDING THE NEXT NUMBER

Ex 17:

$$0, 1, 2, 3, 4, \boxed{5}.$$

Answer:

$$1 \overset{+1}{\rightarrow} 2 \overset{+1}{\rightarrow} 3 \overset{+1}{\rightarrow} 4 \overset{+1}{\rightarrow} \boxed{5}$$

Ex 18:

$$7, 6, 5, 4, \boxed{3}.$$

Answer:

$$7 \overset{-1}{\rightarrow} 6 \overset{-1}{\rightarrow} 5 \overset{-1}{\rightarrow} 4 \overset{-1}{\rightarrow} \boxed{3}$$

Ex 19:

$$0, 2, 4, 6, \boxed{8}.$$

Answer:

$$0 \overset{+2}{\rightarrow} 2 \overset{+2}{\rightarrow} 4 \overset{+2}{\rightarrow} 6 \overset{+2}{\rightarrow} \boxed{8}$$

Ex 20:

$$1, 3, 5, 7, \boxed{9}.$$

Answer:

$$1 \overset{+2}{\rightarrow} 3 \overset{+2}{\rightarrow} 5 \overset{+2}{\rightarrow} 7 \overset{+2}{\rightarrow} \boxed{9}$$

Ex 21:

$$10, 8, 6, 4, \boxed{2}.$$

Answer:

$$10 \overset{-2}{\longrightarrow} 8 \overset{-2}{\longrightarrow} 6 \overset{-2}{\longrightarrow} 4 \overset{-2}{\longrightarrow} \boxed{2}$$

Ex 22:

$$0, 5, 10, 15, \boxed{20}.$$

Answer:

$$0 \overset{+5}{\longrightarrow} 5 \overset{+5}{\longrightarrow} 10 \overset{+5}{\longrightarrow} 15 \overset{+5}{\longrightarrow} \boxed{20}$$

Ex 23:

$$1, 4, 7, 10, \boxed{13}.$$

Answer:

$$1 \overset{+3}{\longrightarrow} 4 \overset{+3}{\longrightarrow} 7 \overset{+3}{\longrightarrow} 10 \overset{+3}{\longrightarrow} \boxed{13}$$

Ex 24:

$$0, 4, 8, 12, \boxed{16}.$$

Answer:

$$0 \overset{+4}{\longrightarrow} 4 \overset{+4}{\longrightarrow} 8 \overset{+4}{\longrightarrow} 12 \overset{+4}{\longrightarrow} \boxed{16}$$

Ex 25:

$$20, 17, 14, 11, \boxed{8}.$$

Answer:

$$20 \overset{-3}{\longrightarrow} 17 \overset{-3}{\longrightarrow} 14 \overset{-3}{\longrightarrow} 11 \overset{-3}{\longrightarrow} \boxed{8}$$