TIME

A DAY AND NIGHT

A.1 FINDING DAY AND NIGHT

MCQ 1:

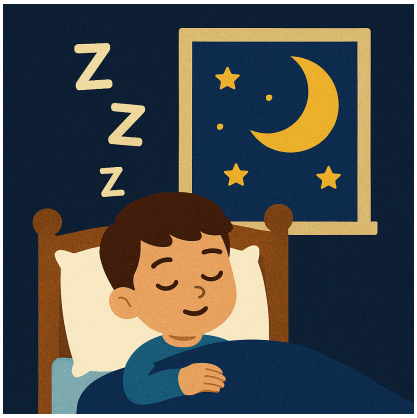

Check the part of the day for this picture:

☐ Day

☒ Night

Answer:

- The child is sleeping. It's quiet time.
- This happens at night.
- Answer: **Night**.

MCQ 2:

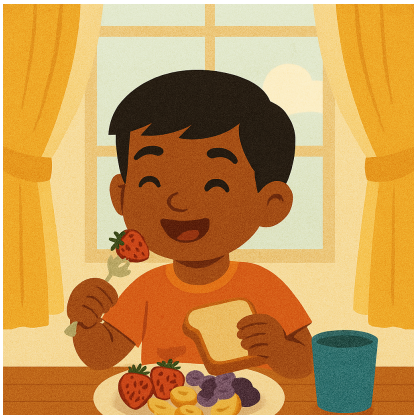

Check the part of the day for this picture:

☒ Day

☐ Night

Answer:

- The child is eating breakfast. Yum!
- This happens during the day.
- Answer: **Day**.

MCQ 3:

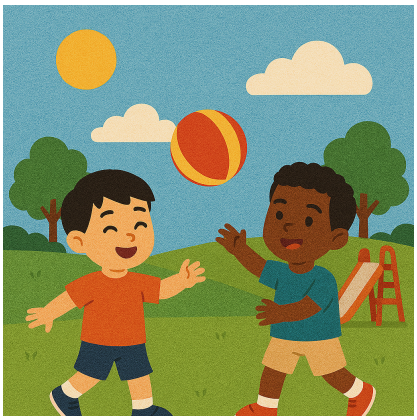

Check the part of the day for this picture:

☒ Day

☐ Night

Answer:

- The children are playing outside. Fun!
- This happens during the day.
- Answer: **Day**.

MCQ 4:

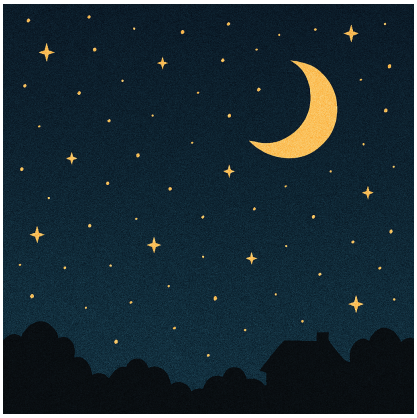

Check the part of the day for this picture:

☐ Morning

☒ Night

Answer:

- The sky is dark with shiny stars.
- This happens at night.
- Answer: **Night**.

MCQ 5:

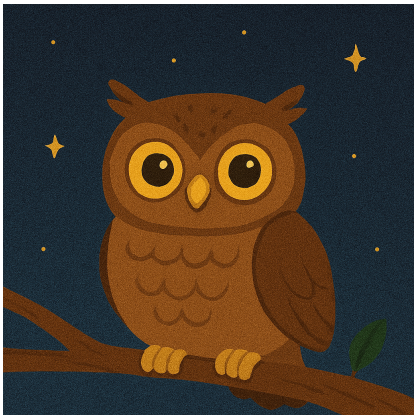

Check the part of the day for this picture:

☐ Day

☒ Night

Answer:

- The owl is awake. Hoo-hoo!
- Owls come out at night.
- Answer: **Night**.

MCQ 6:

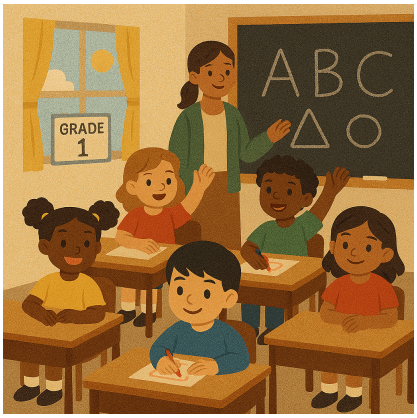

Check the part of the day for this picture:

☒ Day

☐ Night

Answer:

- The kids are learning in class.
- School happens during the day.
- Answer: **Day**.

B ORDER OF THE DAY

B.1 GUESSING THE TIME OF DAY

MCQ 7:

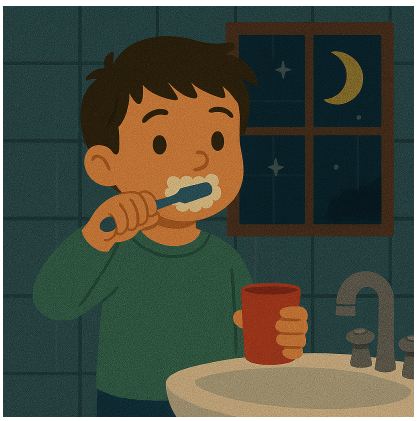

Check the part of the day shown in this picture:

☐ Morning

☐ Noon

☐ Afternoon

☒ Evening

Answer:

- A kid is brushing his teeth. It's getting dark outside.
- This happens in the evening before bed.
- Answer: **Evening**.

MCQ 8:

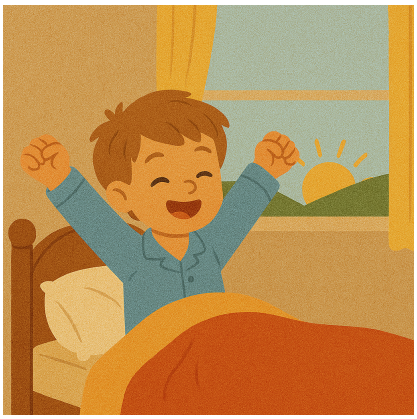

Check the part of the day shown in this picture:

☒ Morning

☐ Noon

☐ Afternoon

☐ Evening

Answer:

- A boy is waking up. Yawn!
- We wake up in the morning.
- Answer: **Morning**.

MCQ 9:

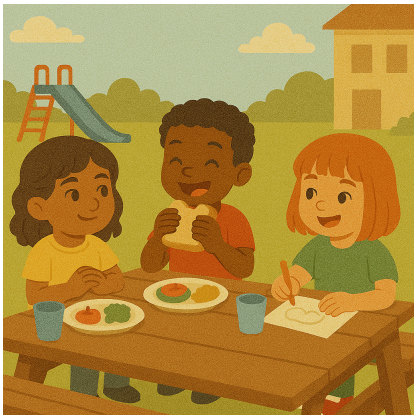

Check the part of the day shown in this picture:

☐ Morning

☒ Noon

☐ Afternoon

☐ Evening

Answer:

- Kids are eating together. Yum!
- We eat lunch at noon.
- Answer: **Noon**.

MCQ 10:

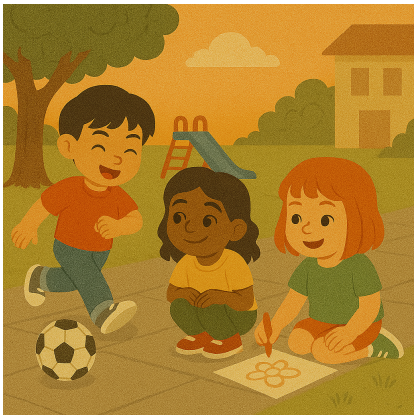

Check the part of the day shown in this picture:

☐ Morning

☐ Noon

☒ Afternoon

☐ Evening

Answer:

- Kids are playing outside.
- The sun is starting to set in the afternoon.
- Answer: **Afternoon**.

C DAYS OF THE WEEK

C.1 DISCOVERING THE NEXT DAY

MCQ 11: What day comes after Tuesday?

☐ Monday

☐ Tuesday

☒ Wednesday

☐ Thursday

☐ Friday

☐ Saturday

☐ Sunday

Answer:

- The days go: Monday, Tuesday, Wednesday, and so on.
- After Tuesday comes Wednesday.
- Answer: **Wednesday**.

MCQ 12: What day comes before Wednesday?

☐ Monday

☒ Tuesday

☐ Wednesday

☐ Thursday

☐ Friday

☐ Saturday

☐ Sunday

Answer:

- The days go: Monday, Tuesday, Wednesday, and so on.
- Before Wednesday is Tuesday.
- Answer: **Tuesday**.

MCQ 13: What day comes after Friday?

☐ Monday

☐ Tuesday

☐ Wednesday

☐ Thursday

☐ Friday

☒ Saturday

☐ Sunday

Answer:

- The days go: Wednesday, Thursday, Friday, Saturday, and so on.

- After Friday comes Saturday.
- Answer: **Saturday**.

MCQ 14: What day comes before Sunday?

☐ Monday
☐ Tuesday
☐ Wednesday
☐ Thursday
☒ Friday
☐ Saturday
☐ Sunday

Answer:

- The days go: Thursday, Friday, Saturday, Sunday, and so on.
- Before Sunday is Saturday.
- Answer: **Saturday**.

MCQ 15: What day comes after Thursday?

☐ Monday
☐ Tuesday
☐ Wednesday
☐ Thursday
☒ Friday
☐ Saturday
☐ Sunday

Answer:

- The days go: Monday, Tuesday, Wednesday, Thursday, Friday, and so on.
- After Thursday comes Friday.
- Answer: **Friday**.

MCQ 16: What day comes before Monday?

☐ Monday
☐ Tuesday
☐ Wednesday
☐ Thursday
☐ Friday
☒ Saturday
☐ Sunday

Answer:

- The days go: Sunday, Monday, Tuesday, and so on.
- Before Monday is Sunday.
- Answer: **Sunday**.

D READING CLOCKS FOR O'CLOCK TIMES

D.1 READING CLOCKS FOR O'CLOCK TIMES

Ex 17:

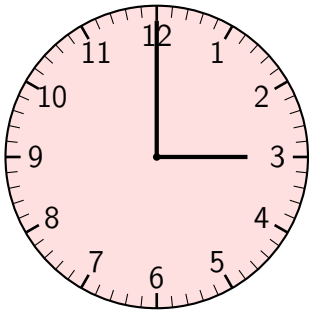

Morning

What time does this clock show?

It's $\boxed{3}$:00 in the morning.

Answer:

- The little hand points to 3. That's the hour.
- It's morning, so the time is 3:00 in the morning.
- Answer: **3:00 in the morning**.

Ex 18:

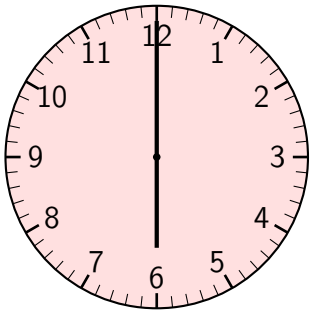

Afternoon

What time does this clock show?

It's $\boxed{6}$:00 in the afternoon.

Answer:

- The little hand points to 6. That's the hour.
- It's afternoon, so the time is 6:00 in the afternoon.
- Answer: **6:00 in the afternoon**.

Ex 19:

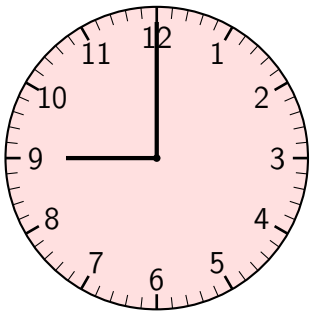

Night

What time does this clock show?

It's $\boxed{9}$:00 at night.

Answer:

- The little hand points to 9. That's the hour.
- It's night, so the time is 9:00 at night.
- Answer: **9:00 at night**.

Ex 20:

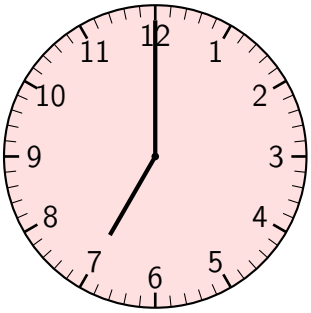

Evening

What time does this clock show?

It's $\boxed{7}$:00 in the evening.

Answer:

- The little hand points to 7. That's the hour.
- It's evening, so the time is 7:00 in the evening.
- Answer: **7:00 in the evening**.

Ex 21:

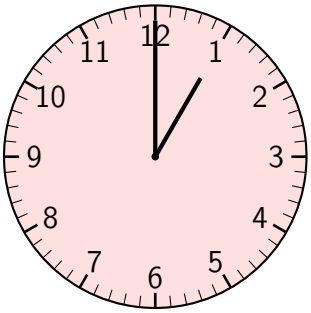

Morning

What time does this clock show?

It's $\boxed{1}$:00 in the morning.

Answer:

- The little hand points to 1. That's the hour.
- It's morning, so the time is 1:00 in the morning.
- Answer: **1:00 in the morning**.